Quiz 2

Data Science for Studying Language & the Mind

Estimated time: 30 minutes

You may need more time if programming is completely new to you, or less if you have some experience already.

Instructions

- The quiz is closed book/note/computer/phone
- If you need to use the restroom, leave your exam and phone with the TA
- You have 60 minutes to complete the quiz. If you finish early, you may turn in your quiz and leave early

Name: _____

PennKey: _____

Lab section TA: _____

Score by topic area

Sampling distribution	
Hypothesis testing	
Correlation	
Model specification	
Total	

The data

This quiz refers to data simulated from Johnson & Newport (1989), who studied the English language proficiency of 46 native Korean or Chinese speakers who arrived in the US between the ages of 3 and 39. The researchers were interested in whether the participants' age of arrival to the United States played a role in their English language proficiency.

The simulated data are stored in the tibble `johnson_newport_1989`. Here is a `glimpse()` at the tibble for your reference:

```
glimpse(johnson_newport_1989)
```

```
Rows: 69
Columns: 4
$ score     <dbl> 270.8899, 270.2497, 267.1322, 268.3546, 263.7737, 263.8069, ~
$ age       <dbl> 0.000000, 0.000000, 0.000000, 0.000000, 0.000000, 0.000000, ~
$ ageGroup  <chr> "0", "0", "0", "0", "0", "0", "0", "0", "0", "0", "0", "0", ~
$ langGroup <chr> "native", "native", "native", "native", "native", "native", ~
```

1 Sampling distribution

Johnson and Newport (1989) reported the mean and standard deviation of participants' scores on the English proficiency test, grouped by an `ageGroup` variable, which divides age into 5 groups. Below we computed the **median** and **IQR** as the descriptive statistics on our simulated data. Then, we used `infer` to generate the sampling distribution for the **17-39 year old age group**, visualize the distribution, and shade the confidence interval.

```
# A. compute descriptive statistics by group
johnson_newport_1989 %>% group_by(ageGroup) %>%
    summarise(n = n(), median = median(score),
        lower = quantile(score, 0.25), upper = quantile(score, 0.75))
```

```
# A tibble: 5 x 5
  ageGroup     n median lower upper
  <chr>    <int>  <dbl> <dbl> <dbl>
1 0           23   268.  268.  270.
2 11-15        8   233.  228.  237.
3 17-39       23   220.  201.  233.
4 3-7          7   271.  269.  273.
5 8-10         8   263.  256.  266.
```

```r
# B. generate the sampling distribution 17-39 group
samp_distribution <- johnson_newport_1989 %>%
    filter(ageGroup == "17-39") %>%
    specify(response = score) %>%
    generate(reps = 1000, type = "bootstrap") %>%
    calculate(stat = "median")
```

```r
# C. get confidence interval
ci <- samp_distribution %>%
    get_confidence_interval(type = "percentile", level = 0.68)
```

```r
# D. visualize sampling distribution and confidence interval
samp_distribution %>%
    visualize() +
    shade_ci(endpoints = ci)
```

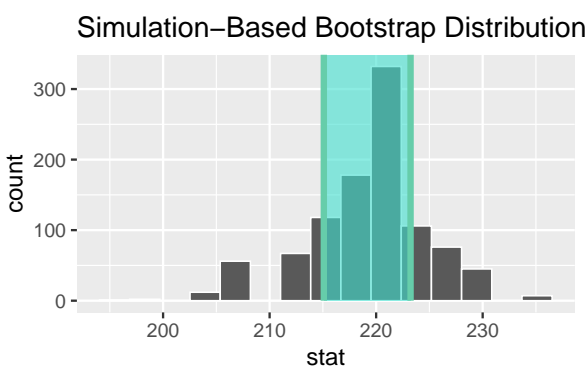

(a) True or false, the descriptive statistics reported above are parametric.

- ☐ True
- ☐ False

(b) The sampling distribution of the median looks approximately Gaussian. The probability densitiy function for the Gaussian distribution is given by which of the following equations?

- ☐ $\frac{\sum_{i=i}^{n} x_i}{n}$
- ☐ $\frac{1}{\sigma\sqrt{2\pi}} \exp\left(-\frac{1}{2}\left(\frac{x-\mu}{\sigma}\right)^2\right)$
- ☐ $\frac{1}{max-min}$
- ☐ $\sqrt{\frac{\sum_{i=1}^{n}(x_i-\overline{x})^2}{n-1}}$

(c) Fill in the blanks in the sentence below to describe what happens *on each repeat* in code B above, in which we constructed the sampling distribution.

Draw _____ data points _____ replacement, compute the _____.

(d) The shaded area of the figure shows a 68% confidence interval. If we were to increase the `level` of confidence to 95%, the confidence interval would become:

- ☐ Narrower
- ☐ Broader
- ☐ Stay the same
- ☐ There's insufficient information to determine this

2 Hypothesis testing

Suppose we want to know whether the participants who arrived as adults (17-39 age group) acheived native performance. We decide to address this question via the 3-step hypothesis testing framework in which we investigate the difference in **medians** between the native English speakers (0 age group) and the 17-39 age group.

```
# A. visualize difference with a boxplot
johnson_newport_1989 %>%
    filter(ageGroup %in% c("0", "17-39")) %>%
    ggplot(aes(y = score, x = ageGroup)) +
    geom_boxplot()
```

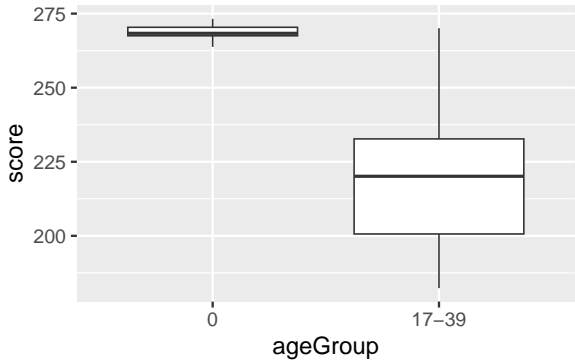

```r
# B. compute observed difference in means
diff_medians <- johnson_newport_1989 %>%
    filter(ageGroup %in% c("0", "17-39")) %>%
    specify(response = score, explanatory = ageGroup) %>%
    calculate(stat = "diff in medians", order = c("0", "17-39"))
```

```r
# C. construct the null distribution with infer
null_distribution <- johnson_newport_1989 %>%
    filter(ageGroup %in% c("0", "17-39")) %>%
    specify(response = score, explanatory = ageGroup) %>%
    hypothesize(null = "independence") %>%
    generate(reps = 1000, type = "permute") %>%
    calculate(stat = "diff in medians", order = c("0", "17-39"))
```

```r
# D. visualize the null and shade p-value
null_distribution %>%
    visualize()  +
    shade_p_value(obs_stat = diff_medians, direction = "both")
```

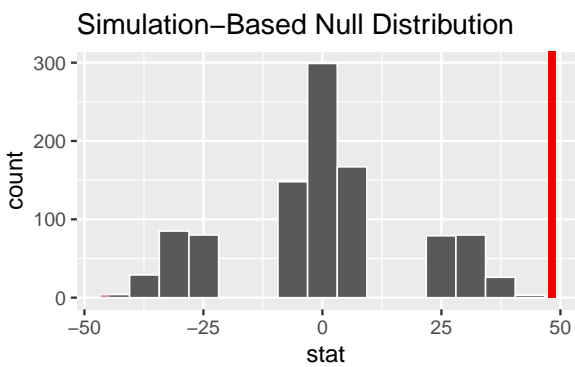

(a) Step 1 is to pose the null hypothesis. True or false, the null hypothesis here is that the observed difference in medians is due age group (age of arrival in the US).

- ☐ True
- ☐ False

(b) Step 2 is to ask, if the null hypothesis is true, how likely is our observed pattern of results? We quantify this likelihood with:

- ☐ diff in medians
- ☐ correlation
- ☐ liklihood estimation
- ☐ p-value

(c) Step 3 is to decide whether to reject the null hypothesis. Johnson and Newport concluded that the two groups were significantly different from each other, suggesting that participants who arrived to the US after age 17 did not acheive native proficiency. This implies that they:

- ☐ Reject the null hypothesis
- ☐ Fail to reject the null hypothesis
- ☐ Prove the research hypothesis to be true
- ☐ Prove the null hypothesis to be true

(d) When we calculate the p-value from the simulated null distribution using the `get_p_value()` function, we get $\mathbf{p = 0}$. Is this a problem? Why or why not? Explain what a p-value of 0 means in this context.

3 Correlation

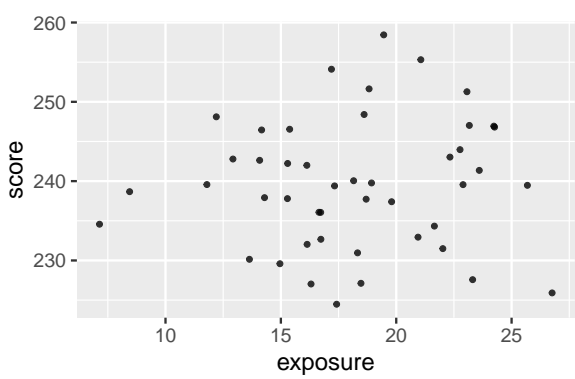

Johnson and Newport (1989) also wanted to ask whether years of exposure to English predicted score on the English proficiency task. To address this, they computed the correlation between score and exposure.

(a) Given the scatterplot of these data, which of the following could be their observed correlation?

- ☐ -0.88
- ☐ 0.88
- ☐ 0.16
- ☐ 0.5

(b) True or false, the correlations computed on these data were subject to sampling variability.

- ☐ True
- ☐ False

(c)

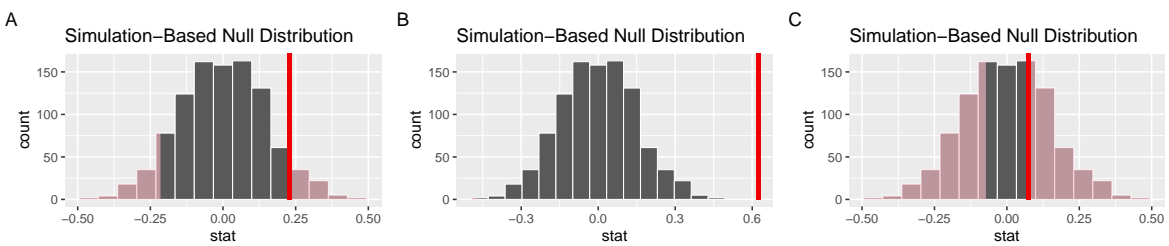

Johnson and Newport used hypothesis testing to determine whether the correlation they observed was significantly different from zero. We computed a p-value of `0.624` on the correlation we observed in our simulated data. Which figure could represent this p-value visualized on a null distribution generated nonparametrically from 1000 repetitions?

(d) What type of relationship does the correlation between years of exposure and score suggest?

- ☐ Linear
- ☐ Nonlinear
- ☐ Independence
- ☐ Permute

4 Model specification

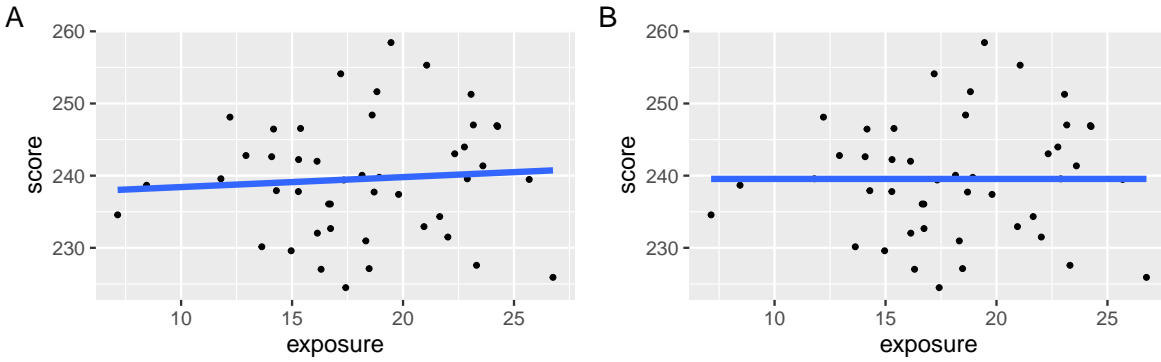

Below are two different models, A and B, of Johnson and Newport's data on whether years of exposure to English predict participant scores on the grammaticality judgement task. The models are fitted with information about both measures.

(a) Which of the following best describes model B?

- ☐ supervised learning, classification model
- ☐ supervised learning, regression model
- ☐ unsupervised learning, classification model
- ☐ unsupervised learning, regression model

(b) Suppose that a model is specified with one response and one explanatory variables. Which of the following could be used to express the model? Choose all that apply.

- ☐ $y = ax + b$
- ☐ $y = w_0 + w_1 x_1 + w_2 x_2$
- ☐ $y = \beta_0 + \beta_1 x_1 + \epsilon$
- ☐ $y = X\beta + \varepsilon$

(c) Which of the following model terms are included in model A?

- ☐ intercept
- ☐ main
- ☐ interaction
- ☐ transformation

(d) Which of the following model terms are included in model B?

- ☐ intercept
- ☐ main
- ☐ interaction
- ☐ transformation